Name

Measurement and Data

3.MD.5, 3.MD.5a, 3.MD.5b, 3.MD.6, 3.MD.7, 3.MD.8

CCSS

MY Homework

Lesson 4

Measure Area

Homework Helper

eHelp

Need help? connectED.mcgraw-hill.com

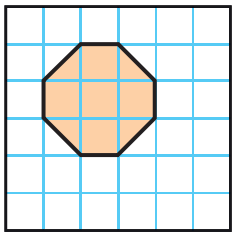

Find the area of the figure at the right if each square unit represents one square centimeter.

1 Count the number of whole squares.

There are 5 whole squares.

2 Count the number of half-squares.

There are 4 half-squares. Four halves equal two wholes.

3 Add.

5 whole squares + 4 half-squares

5 whole squares + 2 whole squares

7 whole squares

So, the area is 7 square units. If each square unit represents one square centimeter, then the area is 7 square centimeters.

Practice

Find the area of each figure.

1.

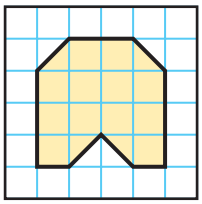

The area is _____ square units.

2.

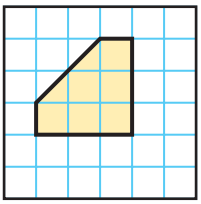

The area is _____ square units.

Copyright © The McGraw-Hill Companies, Inc.

Find the area of each shaded region if one square unit represents one square meter.

3. 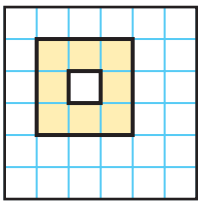

The area is _____ square meters.

4. 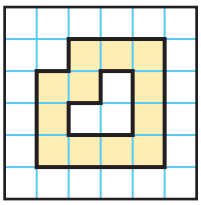

The area is _____ square meters.

Real World Problem Solving

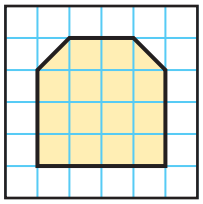

For Exercises 5 and 6, refer to the drawing at the right which represents the area of Elaine's bedroom.

5. What is the area of Elaine's bedroom in square units?

_____

6. Mathematical PRACTICE 8 **Look for a Pattern** If each square unit represents 5 square feet, what is the area of Elaine's bedroom in square feet? Use repeated addition.

_____

Vocabulary Check

Vocab

7. Describe area in your own words.

_____

_____

Test Practice

8.

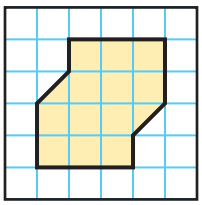

What is the area of the figure at the right?

Ⓐ 12 square units Ⓒ 14 square units

Ⓑ 13 square units Ⓓ 16 square units

Copyright © The McGraw-Hill Companies, Inc.