Name _____

MY Homework

Lesson 3

Hands On: Double a Known Fact

Homework Helper

eHelp Need help? connectED.mcgraw-hill.com

Find 6 × 5.

Decompose, or separate, the factor 6 into two equal addends of 3 + 3. Then you can double the known fact, 3 × 5.

1 Model the known fact, 3 × 5.

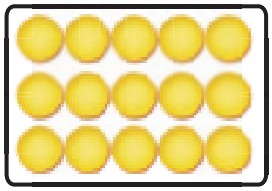

Use counters to make an array that shows 3 rows of 5.

3 × 5 = **15**

2 Double the known fact.

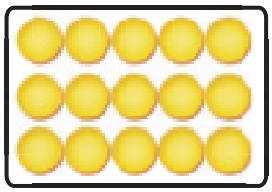

Make another array that shows 3 rows of 5.

3 × 5 = **15**

3 Find 6 × 5.

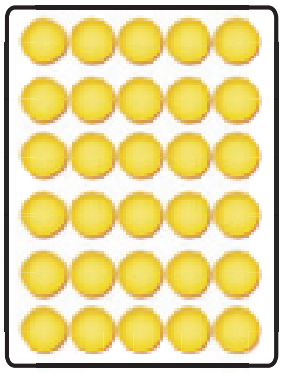

Push the two arrays together into 6 rows of 5.

Add the products from the two arrays:

15 + 15 = 30

The combined arrays show 6 × 5 = 30.

6 × 5 = **30**

Practice

1. Draw counters to model a known fact that will help you find 4 × 5. Draw the model two times.

4 × 5 = _____

Known fact: 2 × 5 = _____

Double the product: 10 + 10 = _____

Copyright © The McGraw-Hill Companies, Inc.

Double the known fact. Write the product it helps you find.

2. $3 \times 7 =$ _____

$3 \times 7 =$ _____

_____ × _____ = _____

3. $3 \times 3 =$ _____

$3 \times 3 =$ _____

_____ × _____ = _____

4. $2 \times 6 =$ _____

$2 \times 6 =$ _____

_____ × _____ = _____

5. $2 \times 9 =$ _____

$2 \times 9 =$ _____

_____ × _____ = _____

Real World Problem Solving

Double a known fact to solve.

6. Dr. Berry sees 3 patients every hour. If she works 8 hours, how many patients does she see?

_____

7. The Johnson twins and the Clayton twins went to the fair. Each child rode 5 rides. What is the total number of times all four children went on a ride?

_____

8. Mathematical PRACTICE 7 **Identify Structure** Vince drinks 4 large glasses of water each day. How many glasses of water does Vince drink in 7 days?

_____

My Work!

Vocabulary Check

Vocab

Choose the correct word(s) to complete each sentence.

known fact decompose

9. One way to _____ the number 8 is to write it as 4 + 4.

10. A fact that you have memorized is a _____.

Copyright © The McGraw-Hill Companies, Inc.